Alberta

Part II: Fix the Map: *The first map is wrong. Make a good map of Alberta.*

Draw:

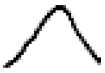 *mountains in the southwest,*

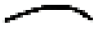 *hills on the east side of the mountains,*

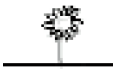 *prairie with sunflowers in the southeast and*

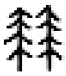 *forest in the north.*

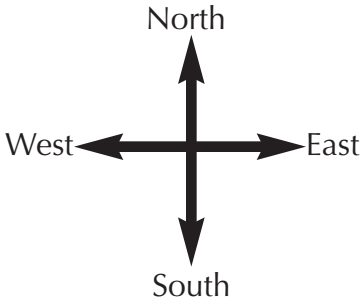

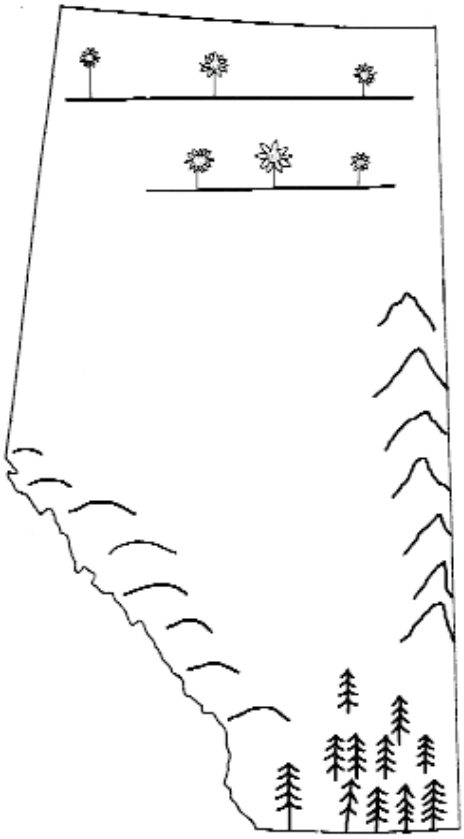

Wrong:

Right:

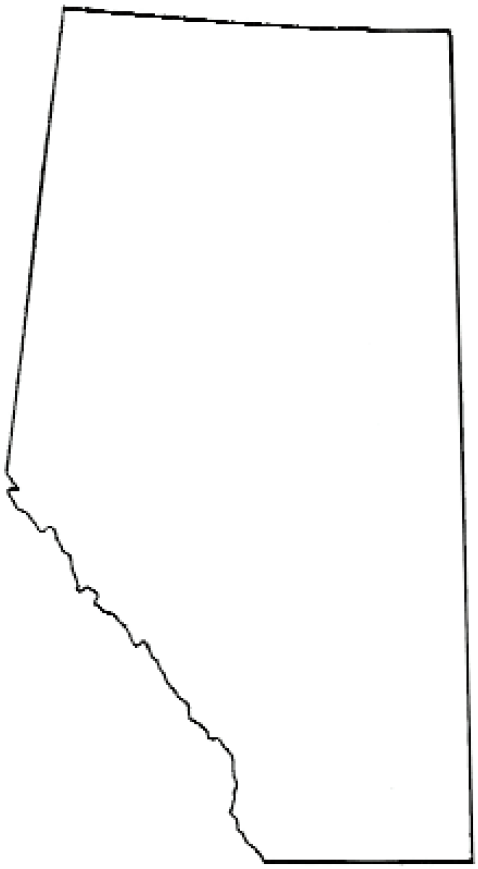